Name: Date:

Class: Teacher:

Time Challenge

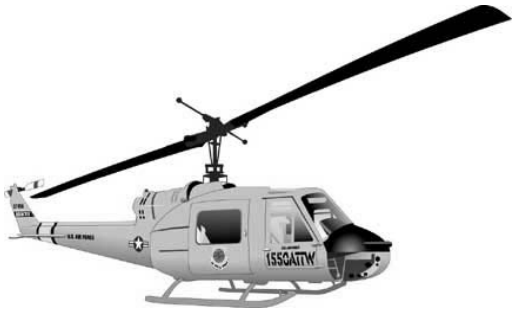

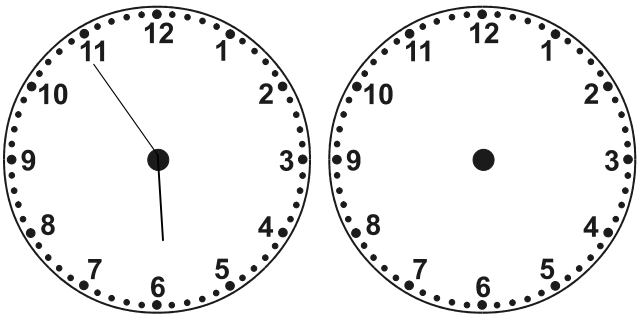

Complete the Activity.

①

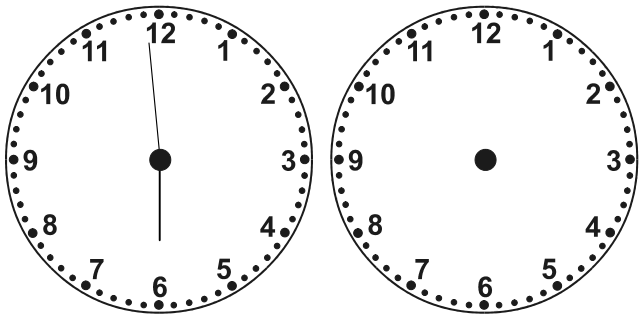

What time will it be in 1 hr 57 min ?

②

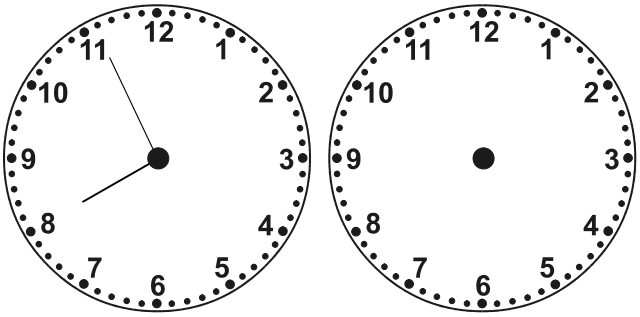

What time will it be in 5 hr 32 min ?

③

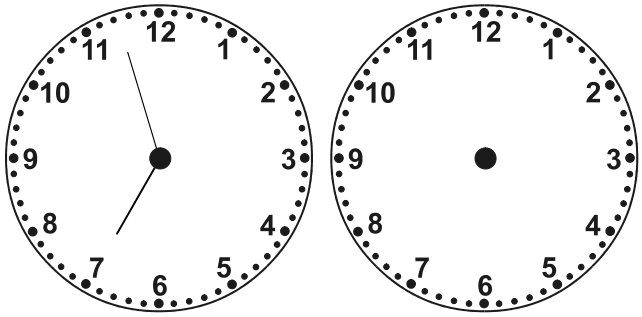

What time will it be in 2 hr 53 min ?

④ What time will it be in 4 hr 15 min ?

copyright cybersleuth-kids.com

Score: