Name: Date:

Teacher: Class:

Percent

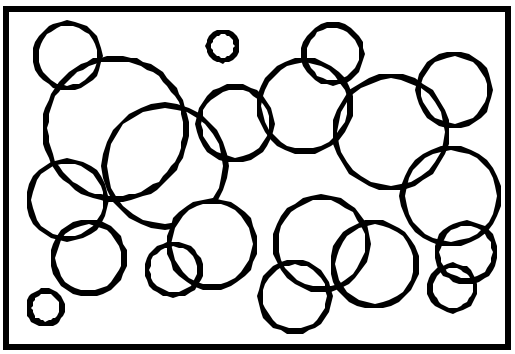

Express as a percent.

1. 0.005 =

2. 0.011 =

3. 0.33 =

4. 0.008 =

5. 0.12 =

6. 0.46 =

7. 1.7 =

8. 0.040 =

9. 0.030 =

10. 0.022 =

©CyberSleuthkids http://cybersleuth-kids.com

Score:

Answer Key Date:

Teacher: Class:

Percent

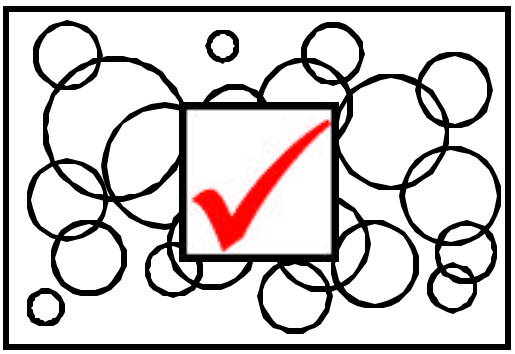

Express as a percent.

1. 0.005 = 0.5%

2. 0.011 = 1.1%

3. 0.33 = 33%

4. 0.008 = 0.8%

5. 0.12 = 12%

6. 0.46 = 46%

7. 1.7 = 170%

8. 0.040 = 4%

9. 0.030 = 3%

10. 0.022 = 2.2%

©CyberSleuthkids http://cybersleuth-kids.com

Score: