Name: Date:

Teacher: Class:

Perimeter and Area

Find the area.

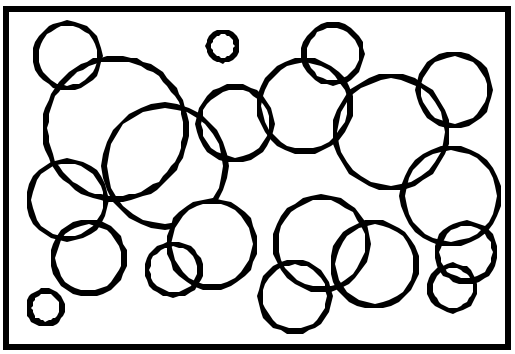

1. _____

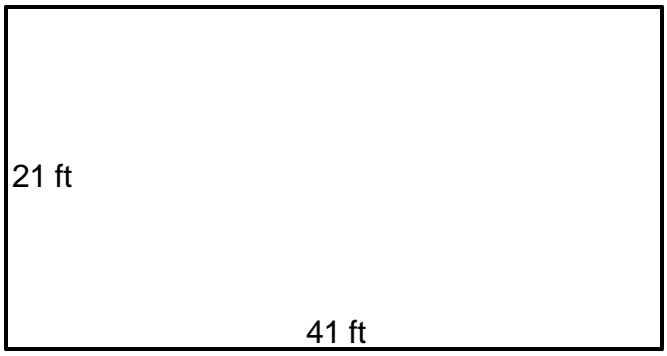

2. _____

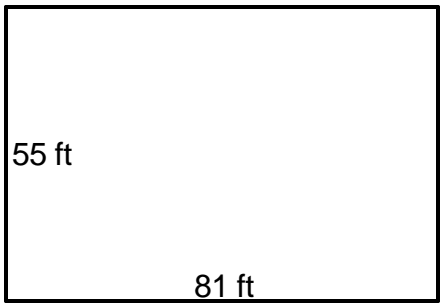

3. _____

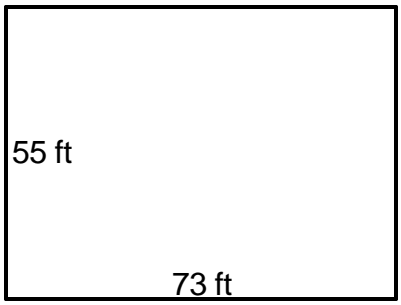

4. _____

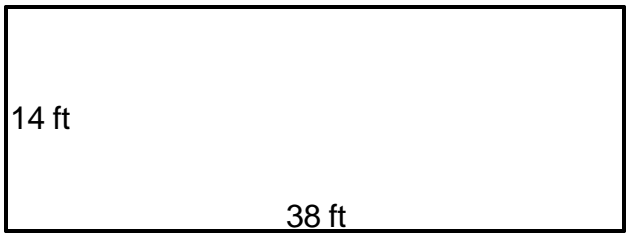

5. _____

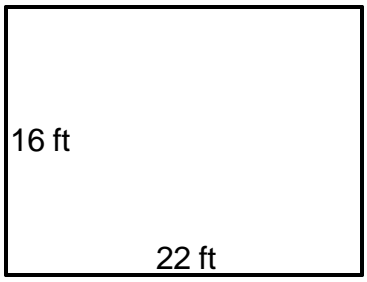

6. _____

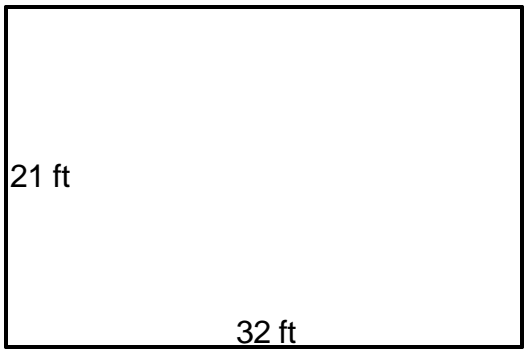

©CyberSleuthkids http://cybersleuth-kids.com

Score:

Answer Key Date:

Teacher: Class:

Perimeter and Area

Find the area.

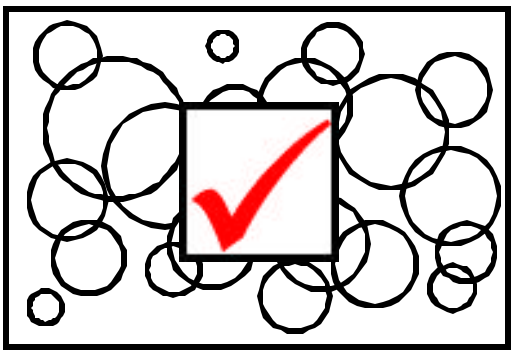

1. A=861ft²

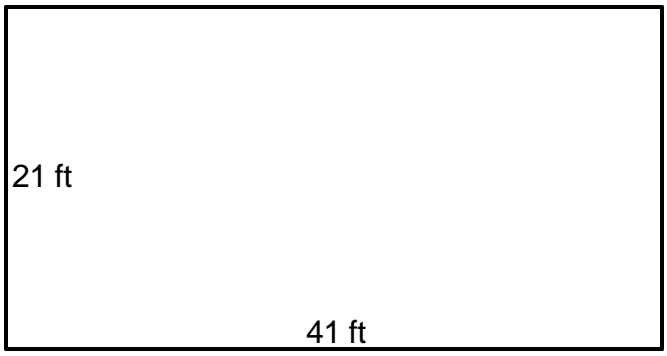

2. A=4,455ft²

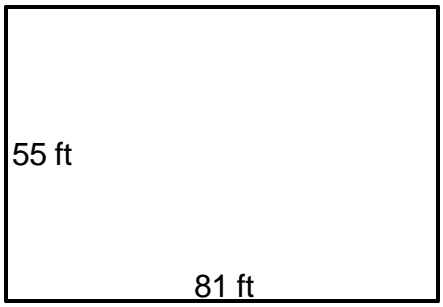

3. A=4,015ft²

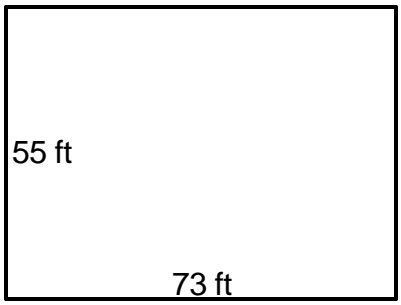

4. A=532ft²

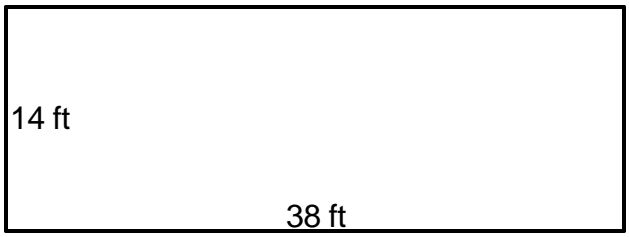

5. A=352ft²

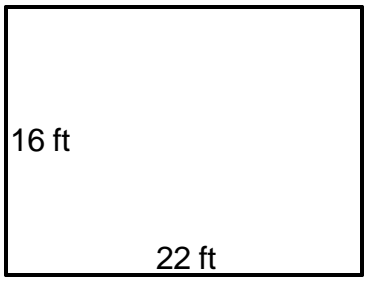

6.

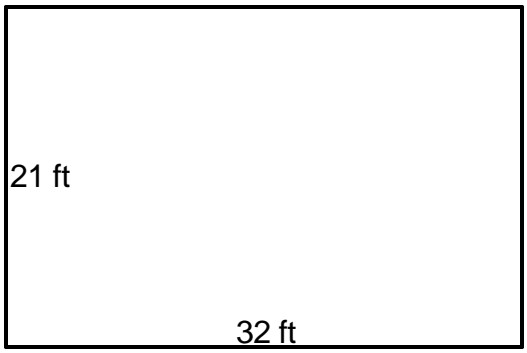

A=672ft²

©CyberSleuthkids http://cybersleuth-kids.com

Score: